tutorified

2.G.A.1 Recognize Congruent Shapes

2.G.A.1: Recognize and draw shapes having specified attributes.

Congruent shapes have the same shape and size. Are these shapes congruent?

1. 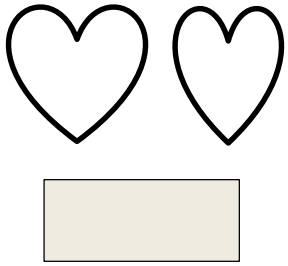

2. 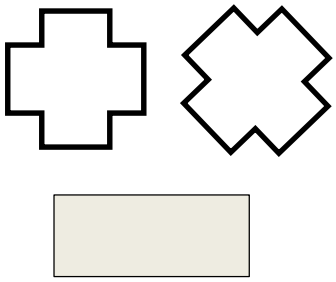

3. 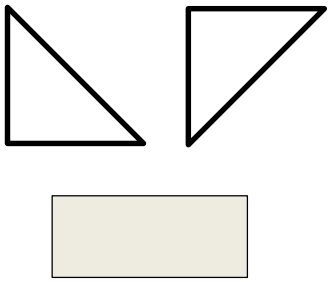

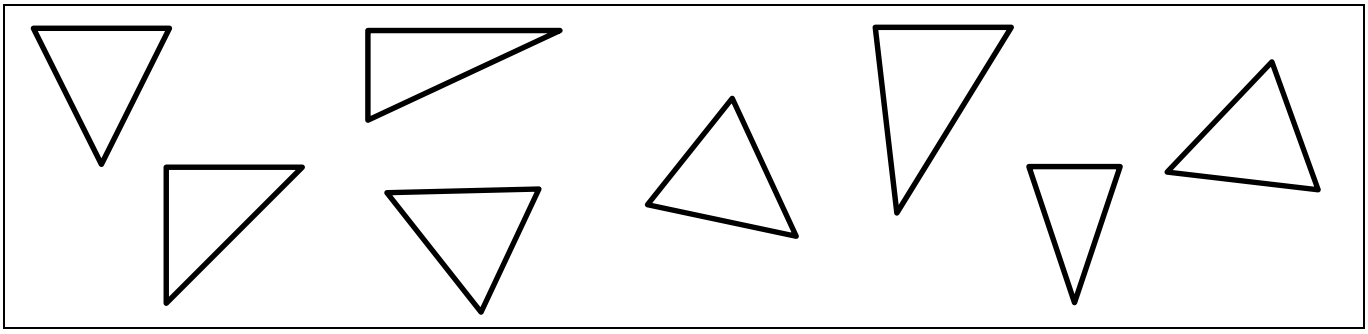

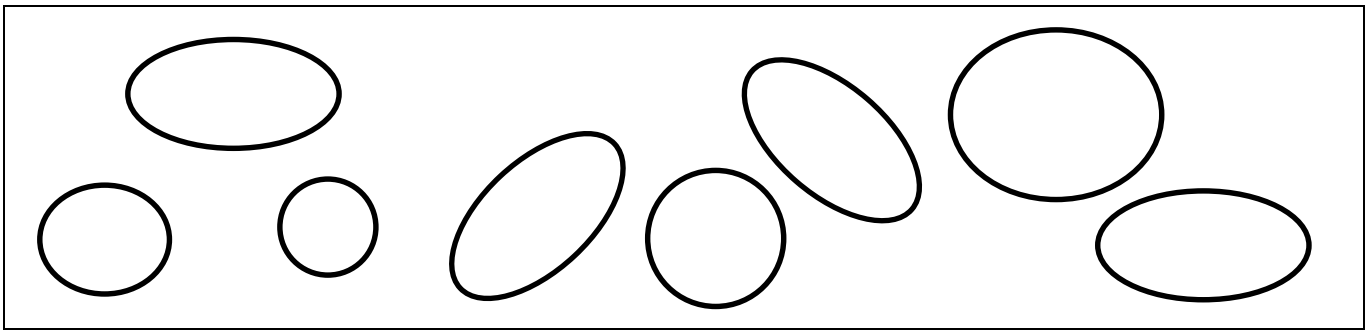

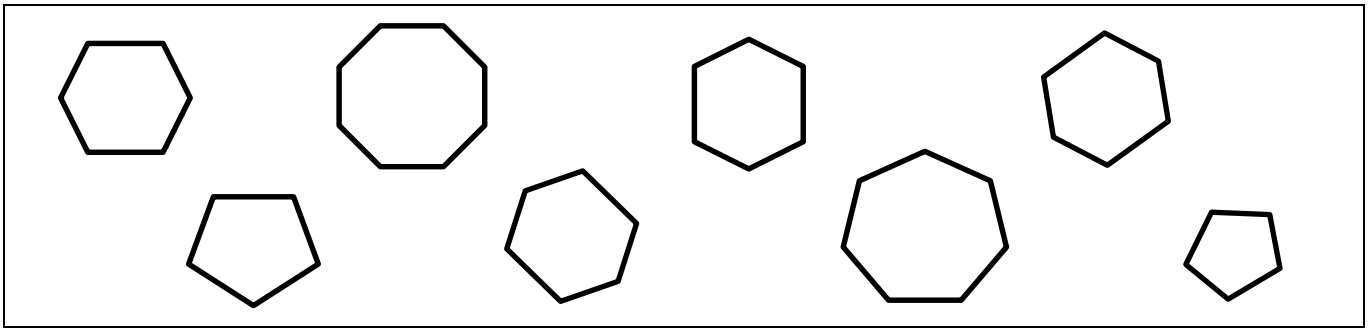

Circle the congruent figures in each box.

©Copyright. All rights reserved to Tutorified.com

tutorified

2.G.A.1 Recognize Congruent Shapes

Answer Key

2.G.A.1: Recognize and draw shapes having specified attributes.

Congruent shapes have the same shape and size. Are these shapes congruent?

1.	2.	3.
No	Yes	Yes

Circle the congruent figures in each box.

©Copyright. All rights reserved to Tutorified.com