tutorified

2.G.A.1 Types of Shape Transformation

2.G.A.1: Recognize and draw shapes having specified attributes.

Circle the correct answer.

1. 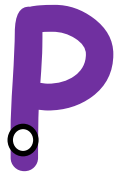	Circle the picture that shows a slide. 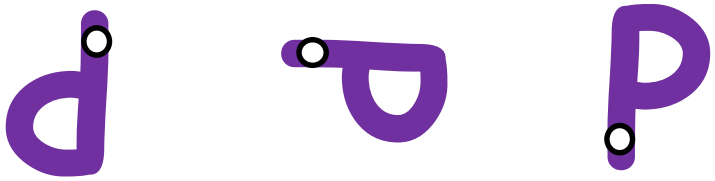
2. 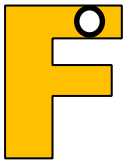	Circle the picture that shows a turn. 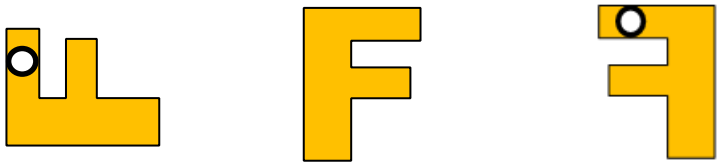
3. 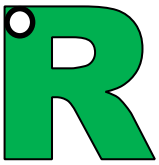	Circle the picture that shows a flip. 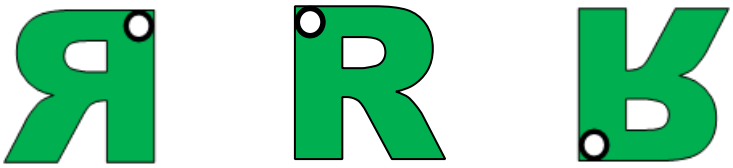
4. 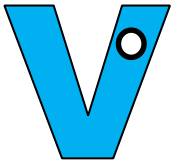	Circle the picture that shows a turn. 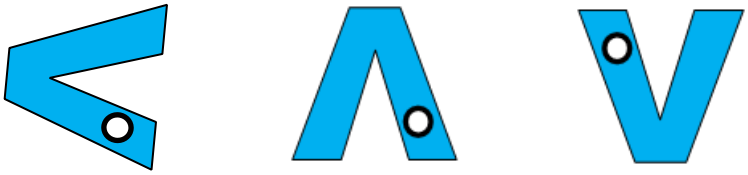

5.

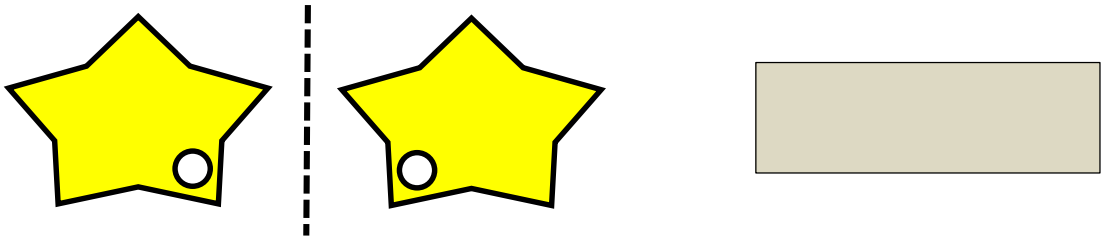

Write slide, turn, or flip to describe how the figure has moved.

©Copyright. All rights reserved to Tutorified.com

tutorified

2.G.A.1 Types of Shape Transformation

Answer Key

2.G.A.1: Recognize and draw shapes having specified attributes.

Circle the correct answer.

1. 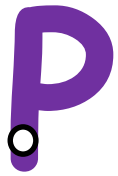	Circle the picture that shows a slide. 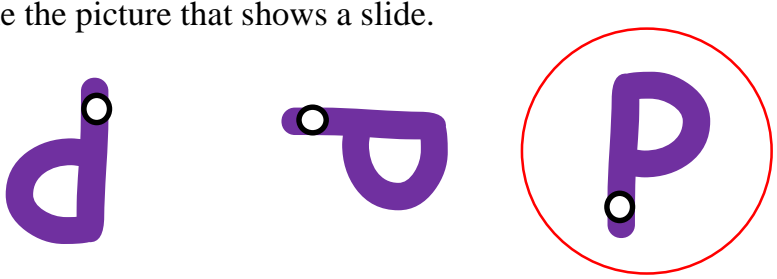
2. 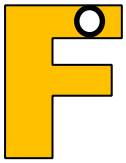	Circle the picture that shows a turn. 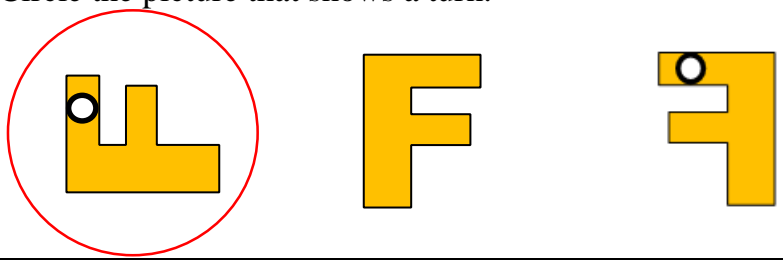
3. 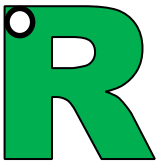	Circle the picture that shows a flip. 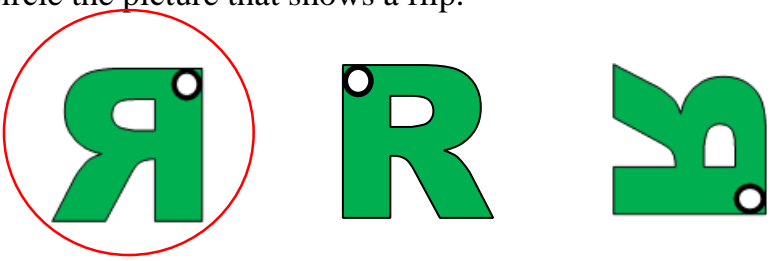
4. 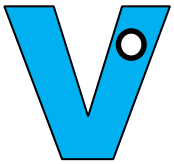	Circle the picture that shows a turn. 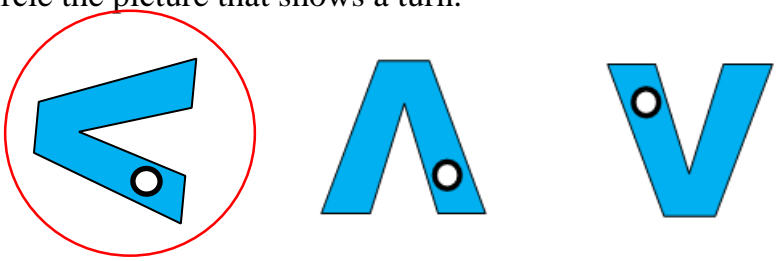

5.

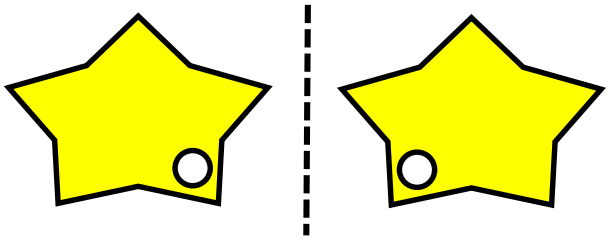

Write slide, turn, or flip to describe how the figure has moved.

FLIP

©Copyright. All rights reserved to Tutorified.com