tutorified

2.MD.A.1 Measure Length Using Real Ruler

2.MD.A1: Measure the length of an object by selecting and using appropriate tools.

Objective: Measure length using nonstandard units.

Example:

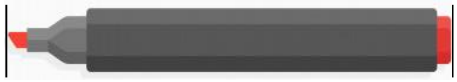

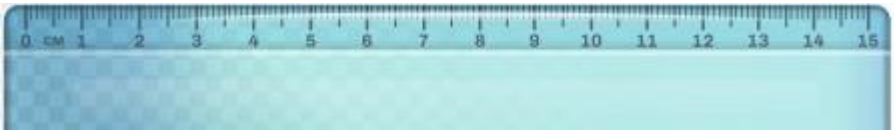

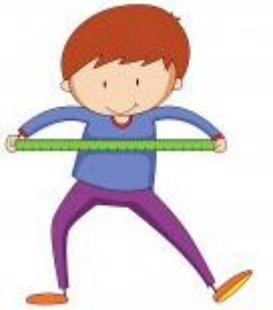

The length of the highlighter pen is about 8 cm.

Use a ruler to measure real objects.

Find the object	Measure
1. 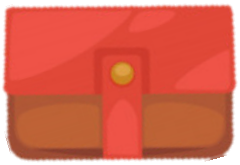 Wallet	about _____ cm
2. 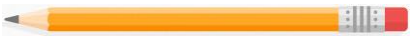 Pencil	about _____ cm
3. 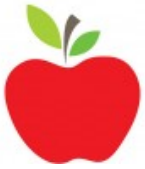 Apple	about _____ cm
4. 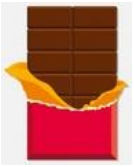 Chocolate bar	about _____ cm
5. 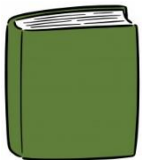 Book	about _____ cm

©Copyright. All rights reserved to Tutorified.com

tutorified

2.MD.A.1 Measure Length Using Real Ruler

Answer Key

2.MD.A1: Measure the length of an object by selecting and using appropriate tools.

Objective: Measure length using nonstandard units.

Example:

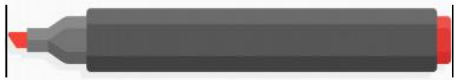

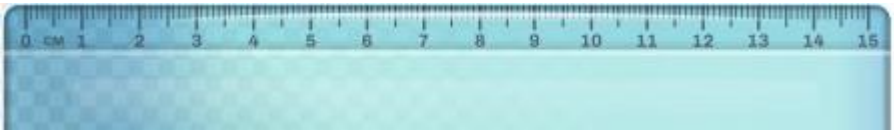

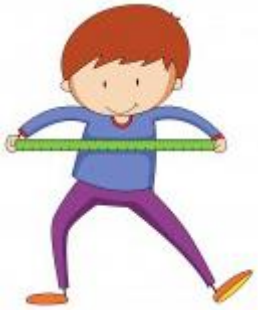

The length of the highlighter pen is about 8 cm.

Find the object	Measure
1. 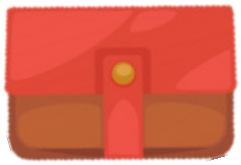 Wallet	Answers may vary
2. 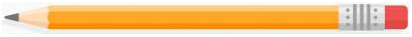 Pencil	Answers may vary
3. 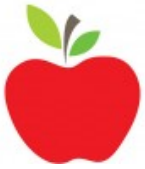 Apple	Answers may vary
4. 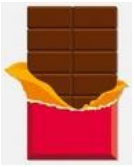 Chocolate bar	Answers may vary
5. 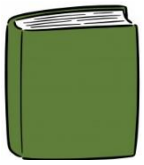 Book	Answers may vary

©Copyright. All rights reserved to Tutorified.com