tutorified

2.MD.A.3 Estimate Lengths Using Centimeters or Meters

2.

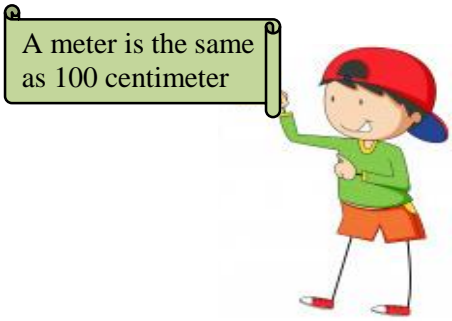

MD.A.3: Estimate lengths using units of inches, feet, centimeters, and meters.

1. Measure short length using centimeters.
2. Measure distances and longer lengths using meters.

Choose the correct unit to measure each object below.

Object	Choose the unit
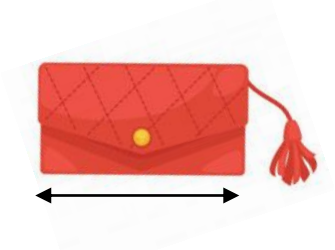	Meters Centimeters
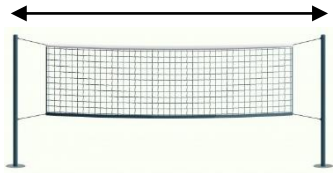	Meters Centimeters
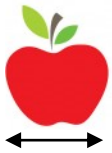	Meters Centimeters
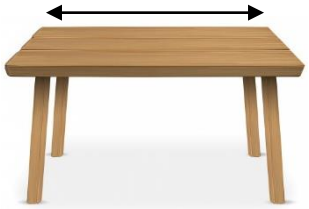	Meters Centimeters
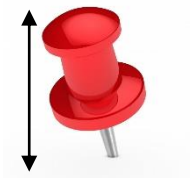	Meters Centimeters

©Copyright. All rights reserved to Tutorified.com

tutorified

2.MD.A.3 Estimate Lengths Using Centimeters or Meters

Answer Key

2.

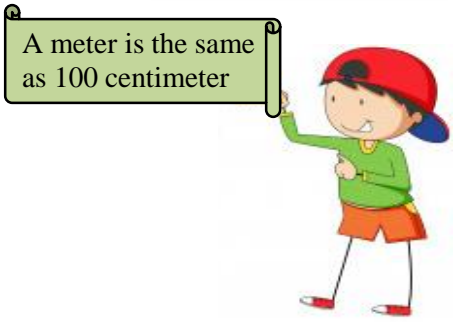

MD.A.3: Estimate lengths using units of inches, feet, centimeters, and meters.

1. Measure short length using centimeters.
2. Measure distances and longer lengths using meters.

Choose the correct unit to measure each object below.

Object	Choose the unit
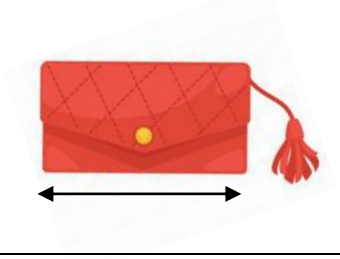	Meters **Centimeters**
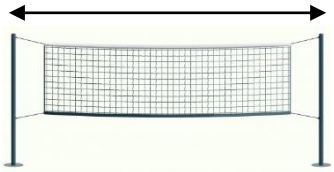	**Meters** Centimeters
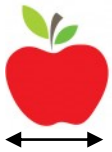	Meters **Centimeters**
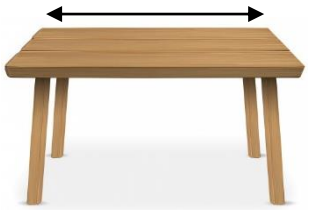	**Meters** Centimeters
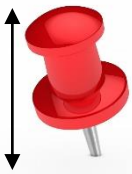	Meters **Centimeters**

©Copyright. All rights reserved to Tutorified.com