tutorified

2.MD.B.5 Estimating Lengths (in Feet)

2.MD.B.5: Use addition and subtraction within 100 to solve word problems involving lengths that are given in the same units.

Distance measures length. Foot is a common unit of distance.		
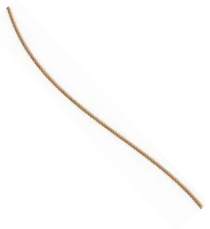	=	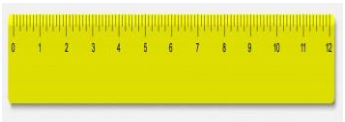
1 foot		12 inches

Circle to show whether each object has length more than or less than 1 foot.

1. 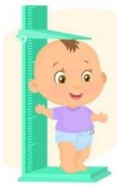 LESS MORE	2. 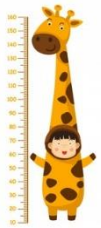 LESS MORE
3. 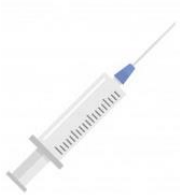 LESS MORE	4. 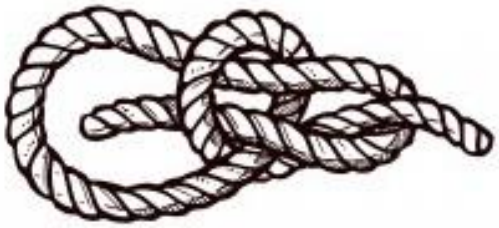 LESS MORE

5. Think of some objects in your home. What object might have a length of 1 foot? Draw and label this object.

©Copyright. All rights reserved to Tutorified.com

tutorified

2.MD.B.5 Estimating Lengths (in Feet)

Answer Key

2.MD.B.5: Use addition and subtraction within 100 to solve word problems involving lengths that are given in the same units.

Distance measures length. Foot is a common unit of distance.		
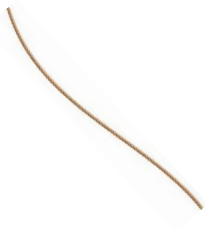	=	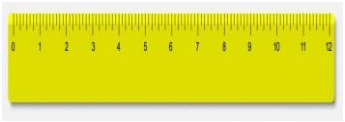
1 foot		12 inches

Circle to show whether each object has length more than or less than 1 foot.

1. 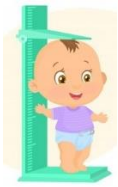 LESS **MORE**	2. 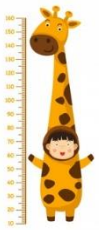 LESS **MORE**
3. 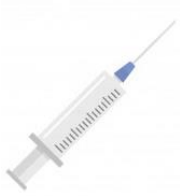 **LESS** MORE	4. 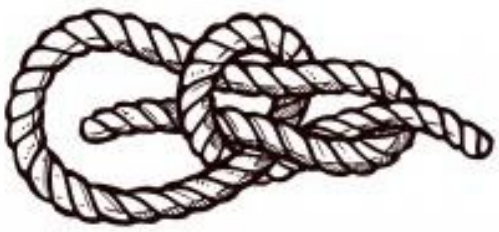 LESS **MORE**

5. Think of some objects in your home. What object might have a length of 1 foot? Draw and label this object.

©Copyright. All rights reserved to Tutorified.com