tutorified

2.MD.C.7 Time Before and After the Hour

2.MD.C.7: Tell and write time from analog and digital clocks to the nearest five minutes

Objective: Tell time as minutes before and after the hour.

You can tell the same time as minutes after the hour or before the next hour.

9:25

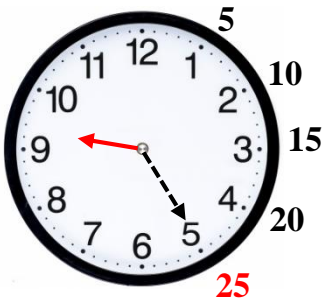

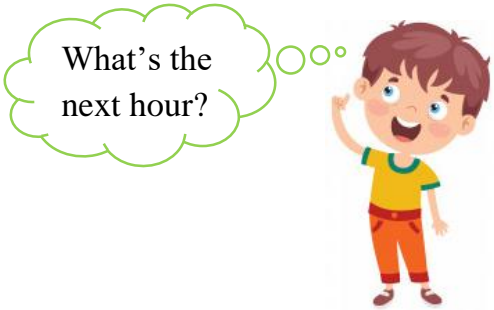

25 minutes after 9.

9:25

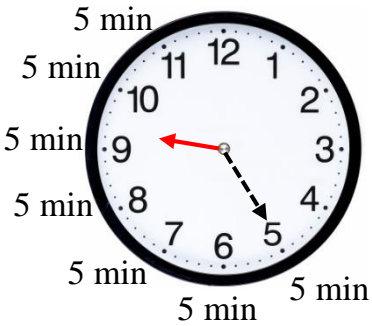

35 minutes after 10.

1. 50 minutes after 2. 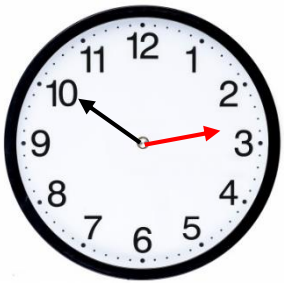 __ : __ ___ minutes before ___.	2. 20 minutes after 7. 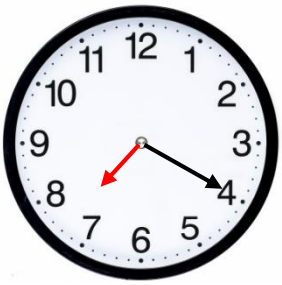 __ : __ ___ minutes before ___.
3. 35 minutes after 5. 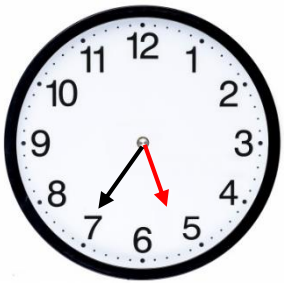 __ : __ ___ minutes before ___.	4. 5 minutes after 4. 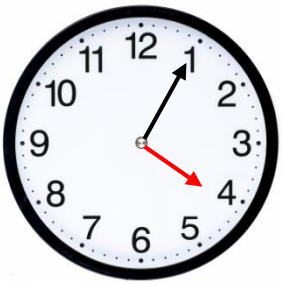 __ : __ ___ minutes before ___.

©Copyright. All rights reserved to Tutorified.com

tutorified

2.MD.C.7 Time Before and After the Hour

Answer Key

2.MD.C.7: Tell and write time from analog and digital clocks to the nearest five minutes

Objective: Tell time as minutes before and after the hour.

You can tell the same time as minutes after the hour or before the next hour.

9:25

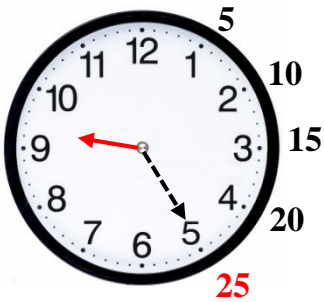

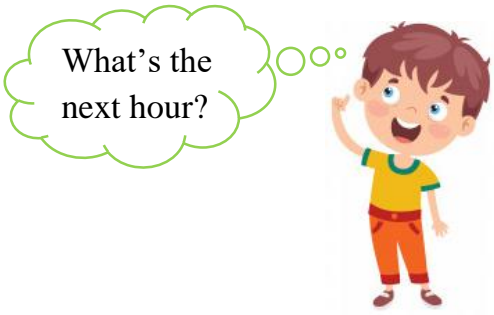

25 minutes after 9.

9:25

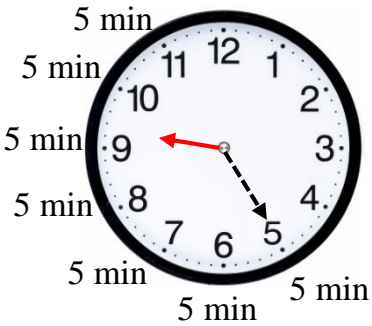

35 minutes after 10.

Write the time in two ways.

1. 50 minutes after 2. 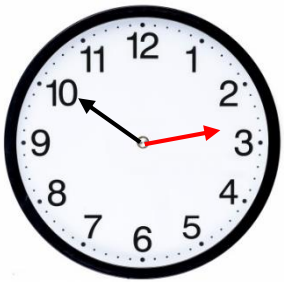 2: 50 15 minutes before 3.	2. 20 minutes after 7. 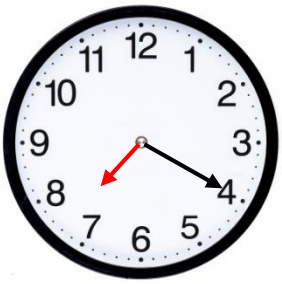 7: 20 40 minutes before 8.
3. 35 minutes after 5. 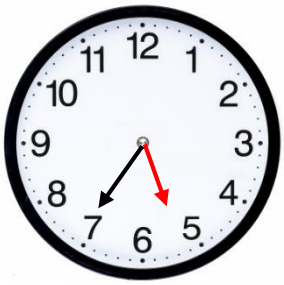 5: 35 25 minutes before 6.	4. 5 minutes after 4. 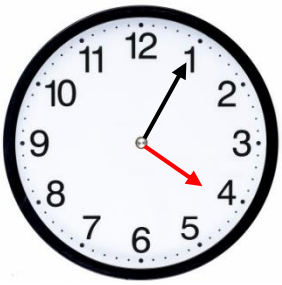 4: 05 55 minutes before 5.

©Copyright. All rights reserved to Tutorified.com