tutorified

2.OA.C.4 Finding Products by Adding Objects (Fruits)

2.OA.C.4: Use addition to find the total number of objects arranged in rectangular arrays.

Circle the correct answer for each multiplication sentence.

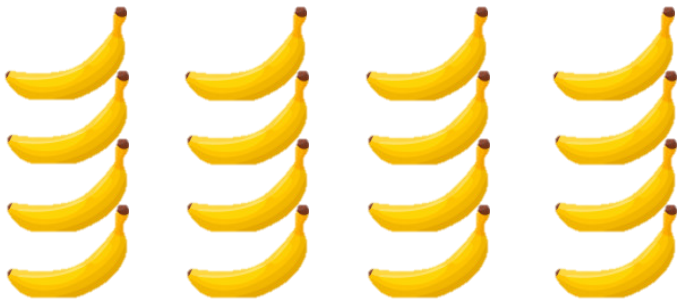

4 x 4 =

16 8 12

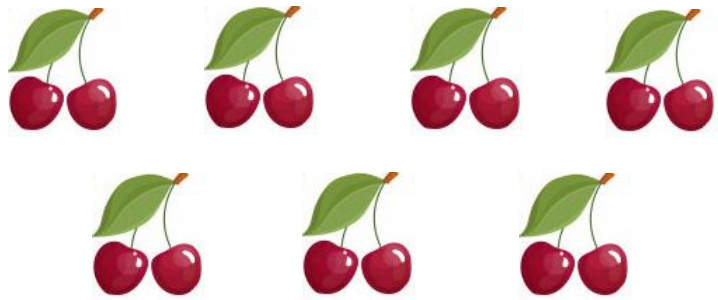

7 x 2 =

14 7 9

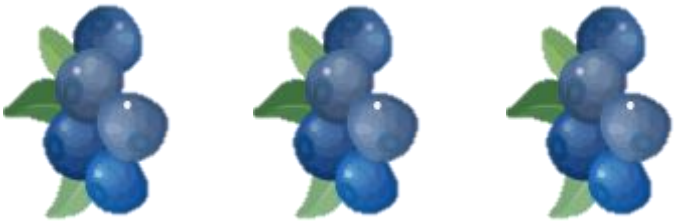

3 x 4 =

6 10 12

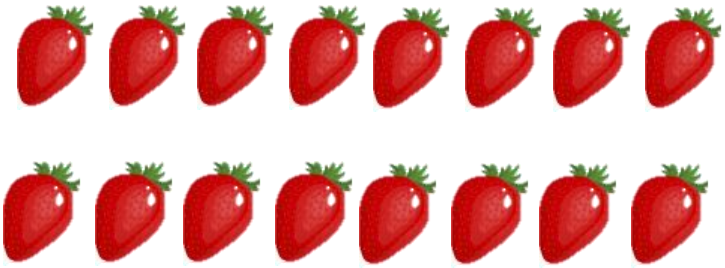

2 x 8 =

8 16 10

©Copyright. All rights reserved to Tutorified.com

tutorified

2.OA.C.4 Finding Products by Adding Objects (Fruits)

Answer Key

2.OA.C.4: Use addition to find the total number of objects arranged in rectangular arrays.

Circle the correct answer for each multiplication sentence.

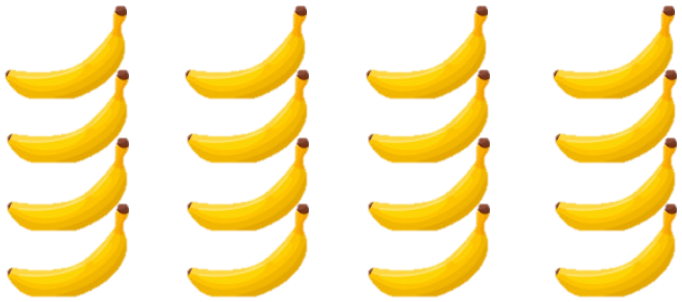

4 x 4 =

16 8 12

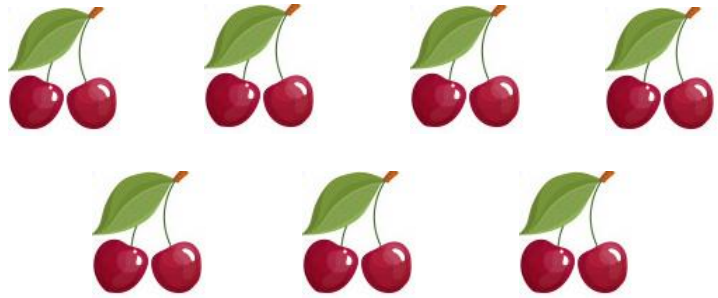

7 x 2 =

14 7 9

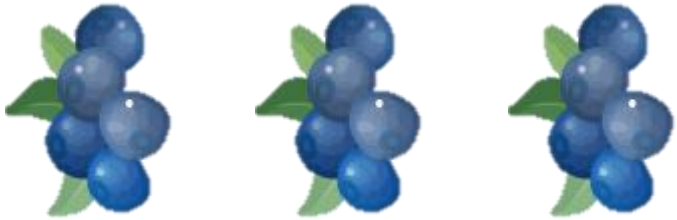

3 x 4 =

6 10 12

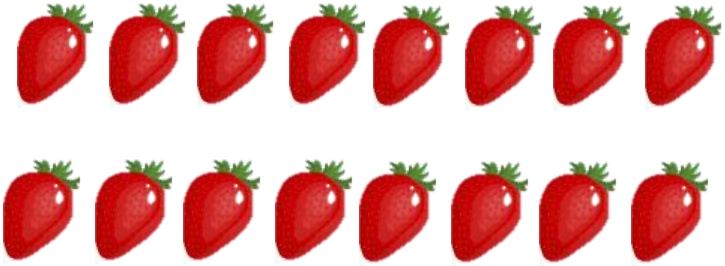

2 x 8 =

8 16 10

©Copyright. All rights reserved to Tutorified.com