tutorified

Capacity

3.MD.A.2: Measure and estimate liquid volumes and masses of objects using standard units.

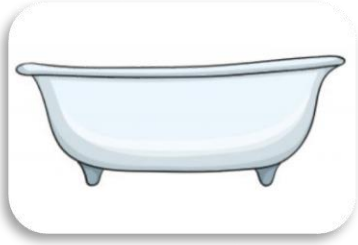 This tub holds **more** than the pail.	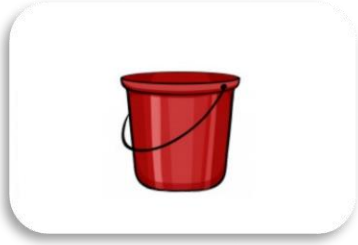 This pail holds **less** than the tub.

Circle the object that holds **more**.

Cross out the object that holds **less**.

1. 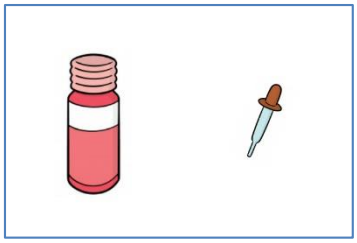	2. 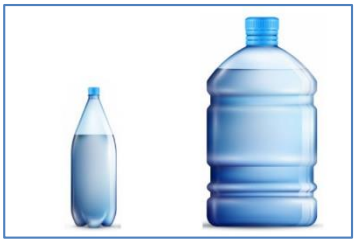
3. 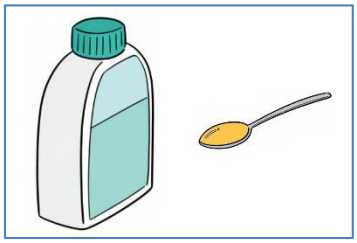	4. 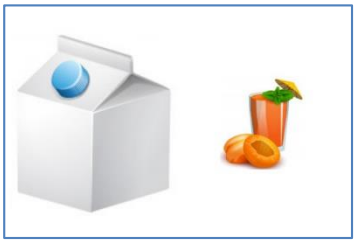
5. 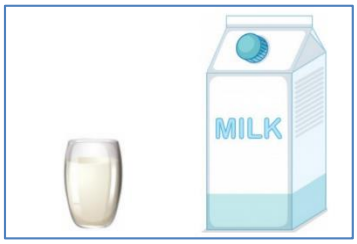	6. 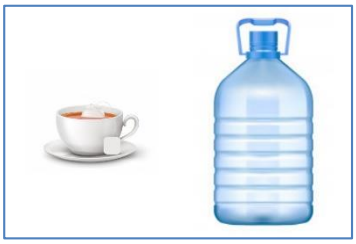

©Copyright. All rights reserved to Tutorified.com

tutorified

Capacity

Answer Key

3.MD.A.2: Measure and estimate liquid volumes and masses of objects using standard units.

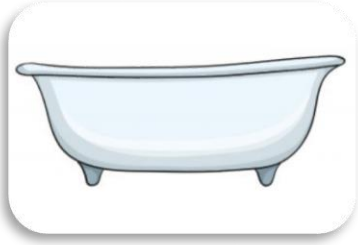 This tub holds **more** than the pail.	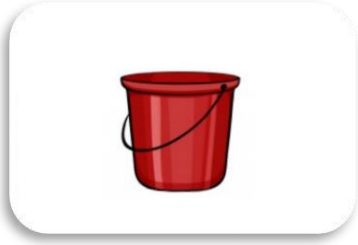 This pail holds **less** than the tub.

Circle the object that holds **more**. Cross out the object that holds **less**.

1. 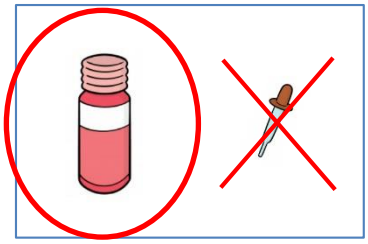	2. 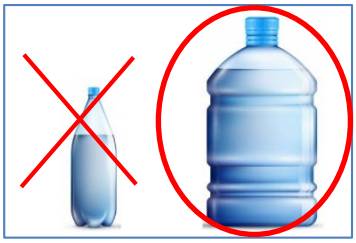
3. 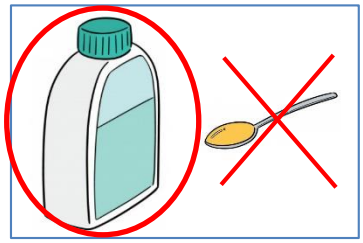	4. 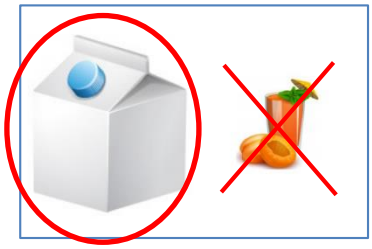
5. 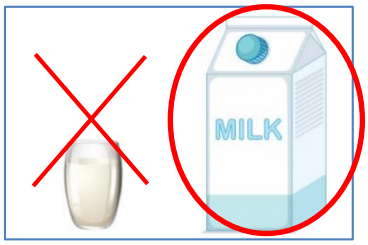	6. 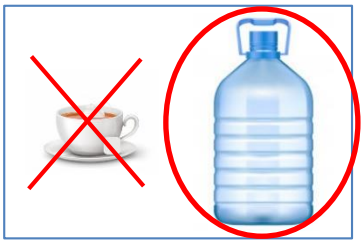

©Copyright. All rights reserved to Tutorified.com