tutorified

3.OA.B.6 Matching Number Sentences

3.OA.B.6: Understand division as an unknown-factor problem.

Draw a line to match the division equation on the left with its inverse multiplication equation on the right.

$24 \div 2 = 12$	$2 \times 6 = 12$
$56 \div 7 = 8$	$3 \times 12 = 36$
$12 \div 6 = 2$	$12 \times 2 = 24$
$32 \div 4 = 8$	$4 \times 8 = 32$
$36 \div 12 = 3$	$7 \times 8 = 56$
$49 \div 7 = 7$	$3 \times 6 = 18$
$18 \div 3 = 6$	$11 \times 4 = 44$
$44 \div 11 = 4$	$7 \times 7 = 49$
$24 \div 4 = 6$	$8 \times 5 = 40$
$40 \div 5 = 8$	$6 \times 4 = 24$

©Copyright. All rights reserved to Tutorified.com

tutorified

3.OA.B.6 Matching Number Sentences

Answer Key

3.OA.B.6: Understand division as an unknown-factor problem.

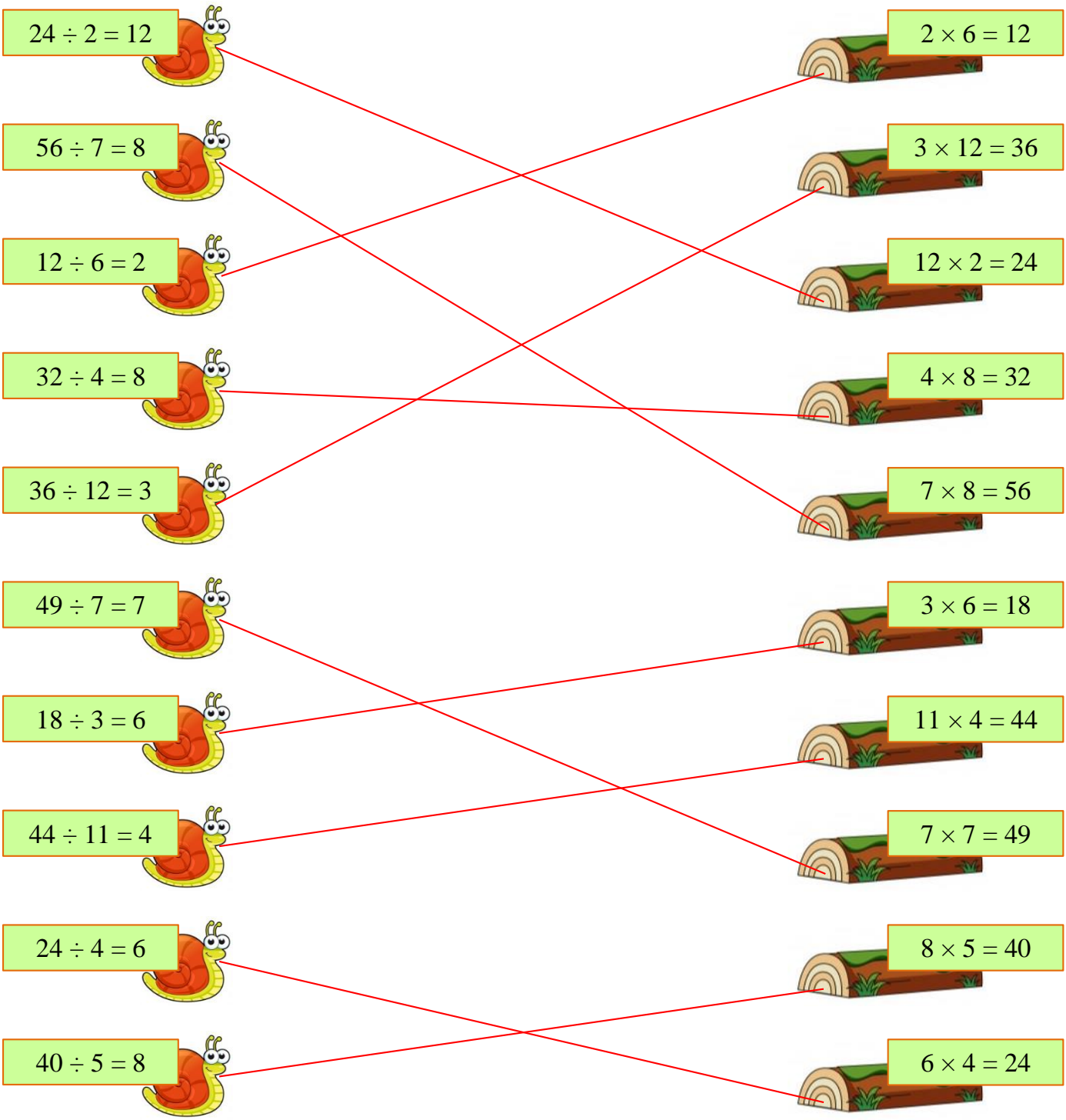

Draw a line to match the division equation on the left with its inverse multiplication equation on the right.

©Copyright. All rights reserved to Tutorified.com