tutorified

5.OA.B.3 Locate Points on a Grid- III

5.OA.B.3 Graph the ordered pairs on a coordinate plane

Follow directions to locate points on a grid.

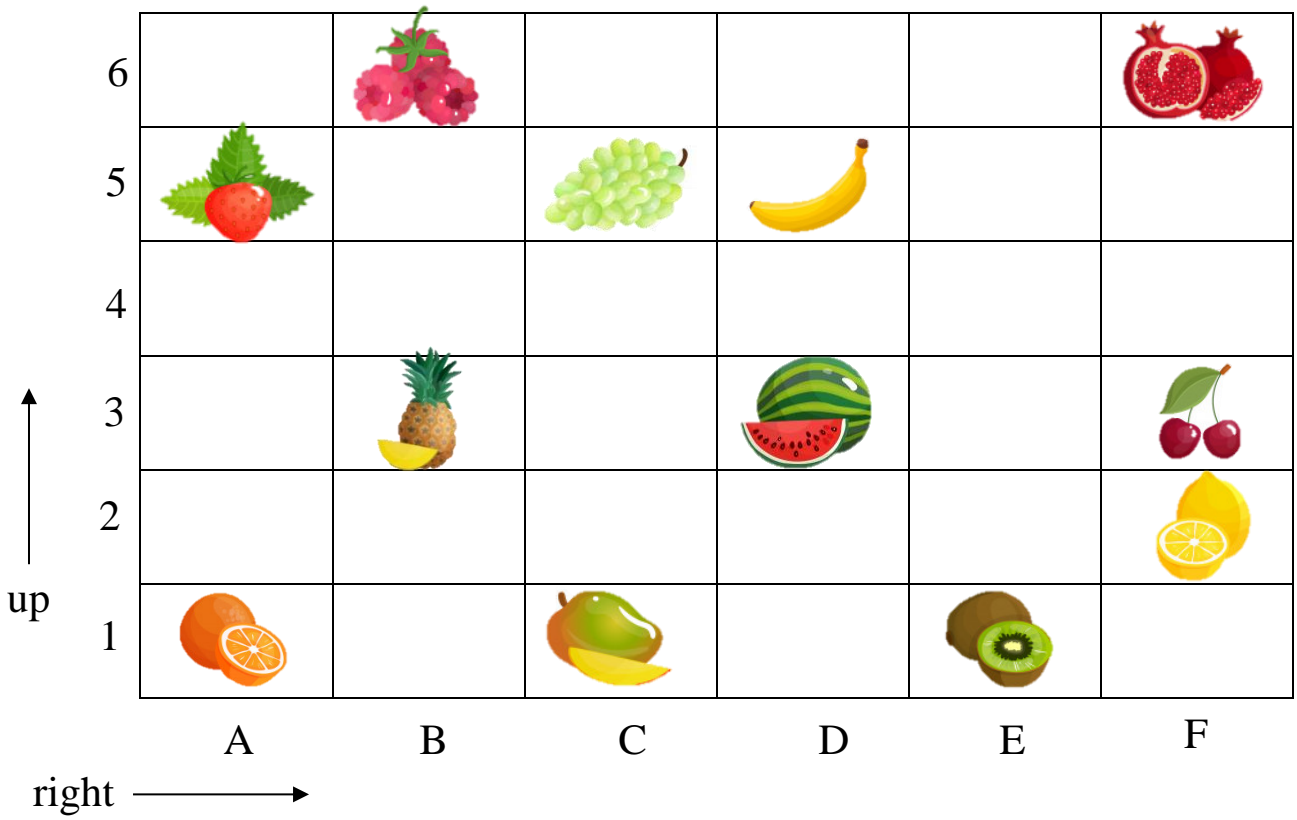

Write the location of each fruit on the grid.

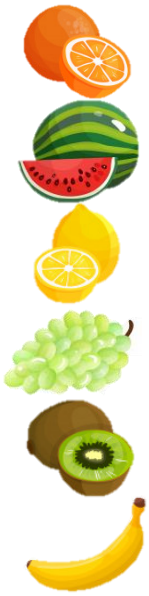

orange	A, 1	cherry	
watermelon		pineapple	
lemon		raspberry	
grapes		pomegranate	
kiwi		mango	
banana		strawberry	

©Copyright. All rights reserved to Tutorified.com

tutorified

5.OA.B.3 Locate Points on a Grid- III

Answer Key

5.OA.B.3 Graph the ordered pairs on a coordinate plane

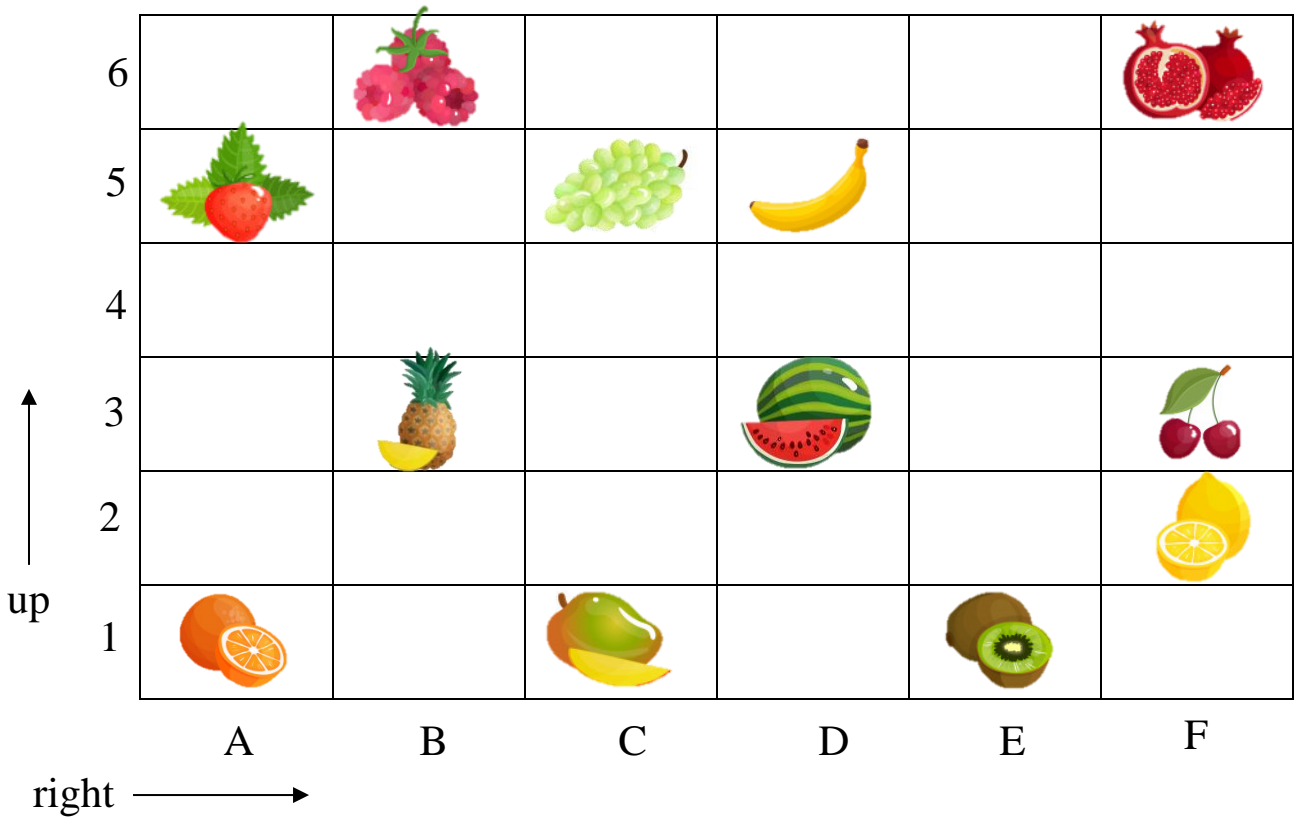

Follow directions to locate points on a grid.

Write the location of each fruit on the grid.

orange	A, 1	cherry	F, 3
watermelon	D, 3	pineapple	B, 3
lemon	F, 2	raspberry	B, 6
grapes	C, 5	pomegranate	F, 6
kiwi	E, 1	mango	C, 1
banana	D, 5	strawberry	A, 5

©Copyright. All rights reserved to Tutorified.com