tutorified

Temperature in Celsius

Write each temperature in ˚C.

1.

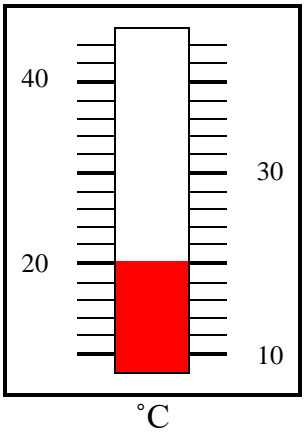

_____

2.

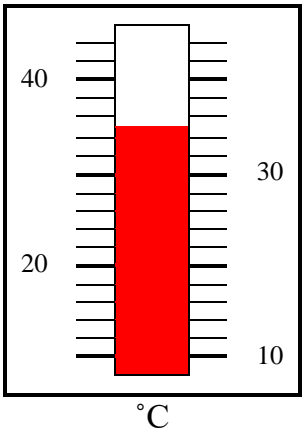

_____

3.

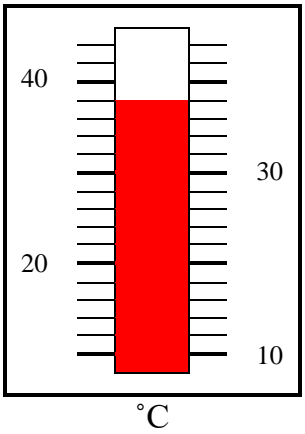

_____

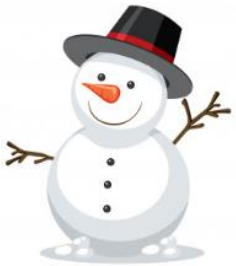

Choose the best temperature for each activity.

4. making a snowman 1 ˚C or 37 ˚C

5. hiking at noon 12 ˚C or 39 ˚C

6. ice skating 4 ˚C or 38 ˚C

7.

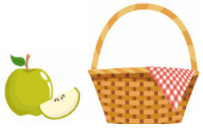

The William Family is enjoying their picnic at a park where some children are riding on their bicycles. Is the outdoor temperature 4 ˚C or 34 ˚C?

_____

8.

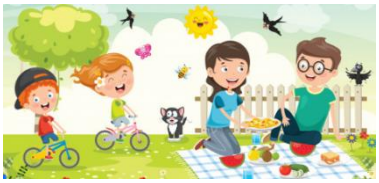

Leonard is wearing a scarf, a beanie, and a pair of gloves. Is the outdoor temperature 2 ˚C or 32 ˚C?

_____

9.

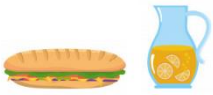

Ken is enjoying his ice cream at the beach under the scorching sun. Is the outdoor temperature 5 ˚C or 35 ˚C?

_____

©Copyright. All rights reserved to Tutorified.com

tutorified

Temperature in Celsius

Answer Key

Write each temperature in ˚C.

1.

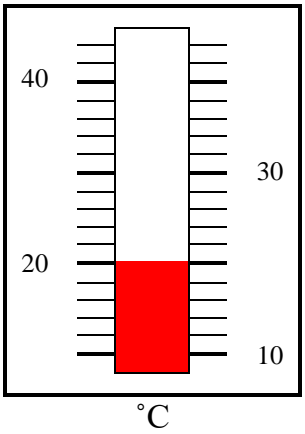

20 ˚C

2.

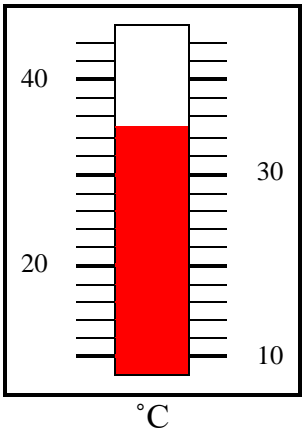

35 ˚C

3.

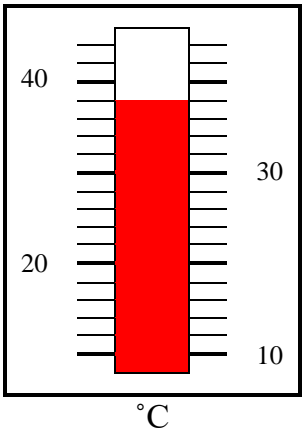

38 ˚C

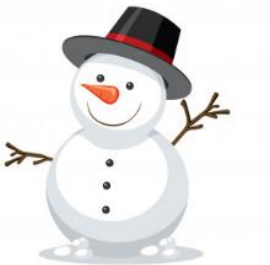

Choose the best temperature for each activity.

4. making a snowman — **1 ˚C** or 37 ˚C

5. hiking at noon — 12 ˚C or **39 ˚C**

6. ice skating — **4 ˚C** or 38 ˚C

7.

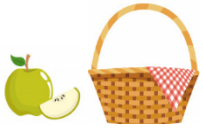

The William Family is enjoying their picnic at a park where some children are riding on their bicycles. Is the outdoor temperature 4 ˚C or 34 ˚C?

34 ˚C

8.

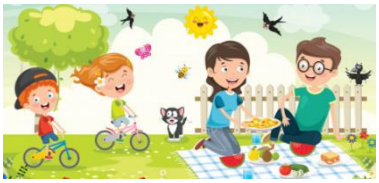

Leonard is wearing a scarf, a beanie, and a pair of gloves. Is the outdoor temperature 2 ˚C or 32 ˚C?

2 ˚C

9.

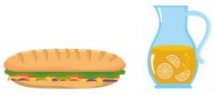

Ken is enjoying his ice cream at the beach under the scorching sun. Is the outdoor temperature 5 ˚C or 35 ˚C?

35 ˚C

©Copyright. All rights reserved to Tutorified.com